Name_____ Date_____

Major, Minor and Perfect Intervals V

Write the note above the given note which completes the interval.

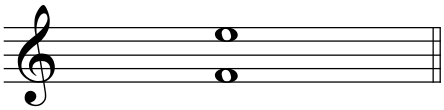

Example

M7

1

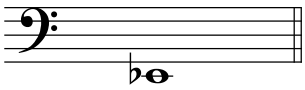

M6

2

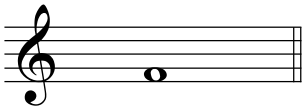

m7

3

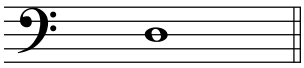

P4

4

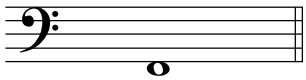

P8

5

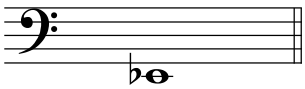

M7

6

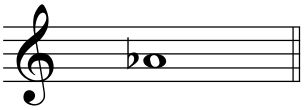

m6

7

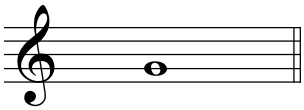

m7

8

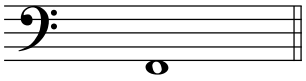

m2

9

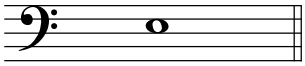

M3

10

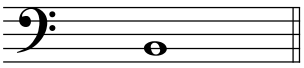

M2

11

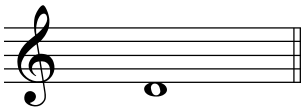

P4

12

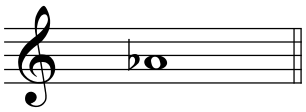

m3

13

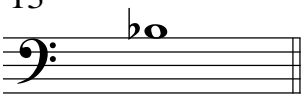

P4

14

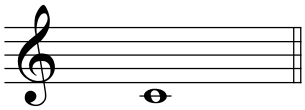

m6

15

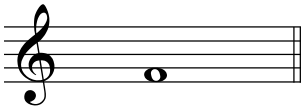

M7

16

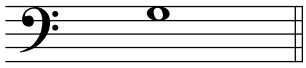

P4

17

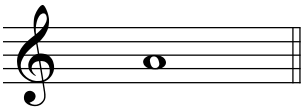

M6

18

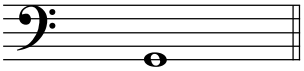

M7

19

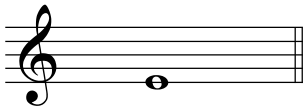

M3

20

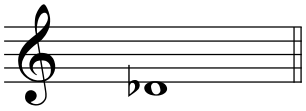

m6

21

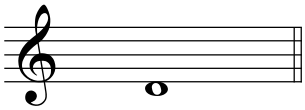

M7

22

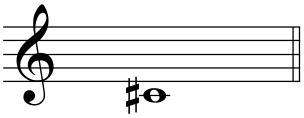

M3

23

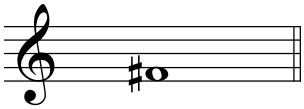

m6

24

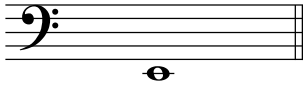

M6

Finale® Worksheets, Copyright © 2009 by MakeMusic, Inc.
MakeMusic grants permission to duplicate this worksheet for non-profit, educational use only, provided each copy includes this copyright notice.
Copies may not be sold or included in any materials offered for sale to the general public.